Anant Design Entrance & Proficiency Test

Bachelor of Design| ADEPT 2024 | Duration : 60 Minutes | Total Marks :50

Welcome to the ADEPT 2024

Please read the following **instructions** carefully before starting the exam:

- The duration of the exam is 60 minutes. Please manage your time wisely.
- The question paper consists of 3 sections and 38 questions.
- Ensure you answer all 38 questions.
- Any form of communication with people or devices is strictly prohibited during the examination •
- Ensure that your name and any other required information are duly filled.
- The exam will automatically close at the end of the designated time.
- There is no negative marking.

Name :

Mother's / Father's Name :

City : **State :**

Phone No :

Email ID :

Section 1 : Logical Thinking / Reasoning Marks : 12 x 2= 24

1.

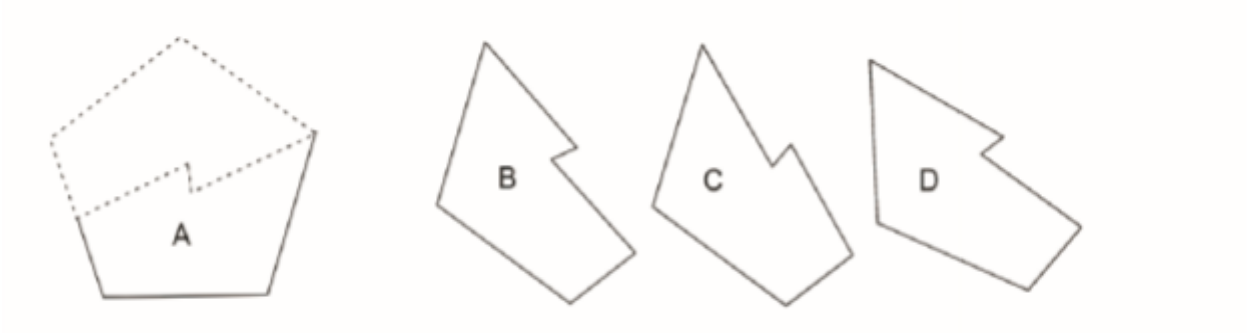

Which of the following two will fit together to form a Pentagon? The given figures are to the scale and you may rotate them.

☐ A and B ☐ A and C ☐ A and D ☐ B and D

2.

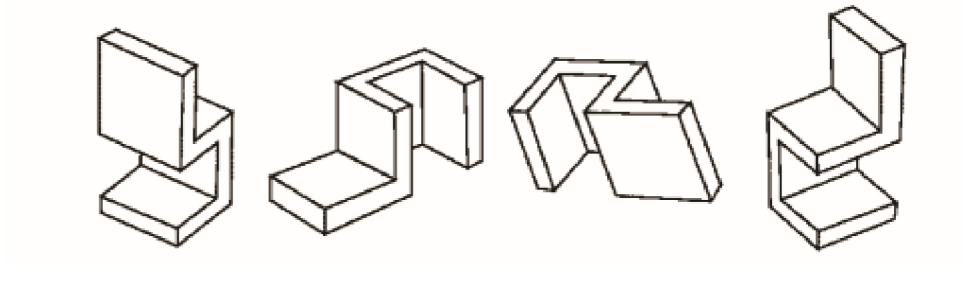

Which of the following two objects are similar?

A B C D

☐ A and B ☐ A and C ☐ B and C ☐ B and D

3.

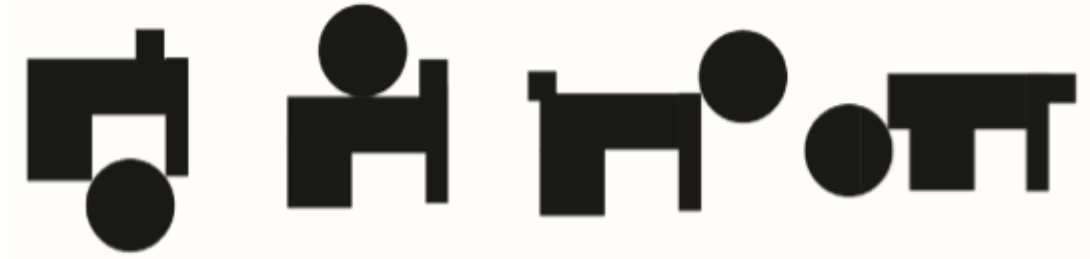

Observe the images below and indicate which two images are equal in surface area?

1 2 3 4

☐ 1 and 2 ☐ 2 and 3 ☐ 1 And 4 ☐ 3 and 4

4.

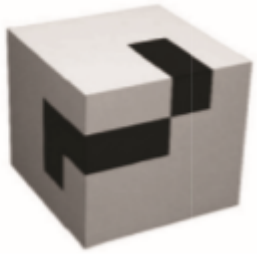

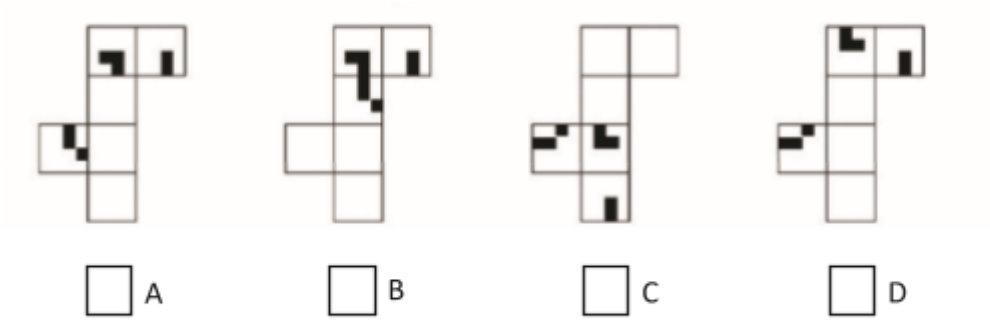

Which of the paper sets when folded along the intermediate borders can form the cube as given in the image below?

5.

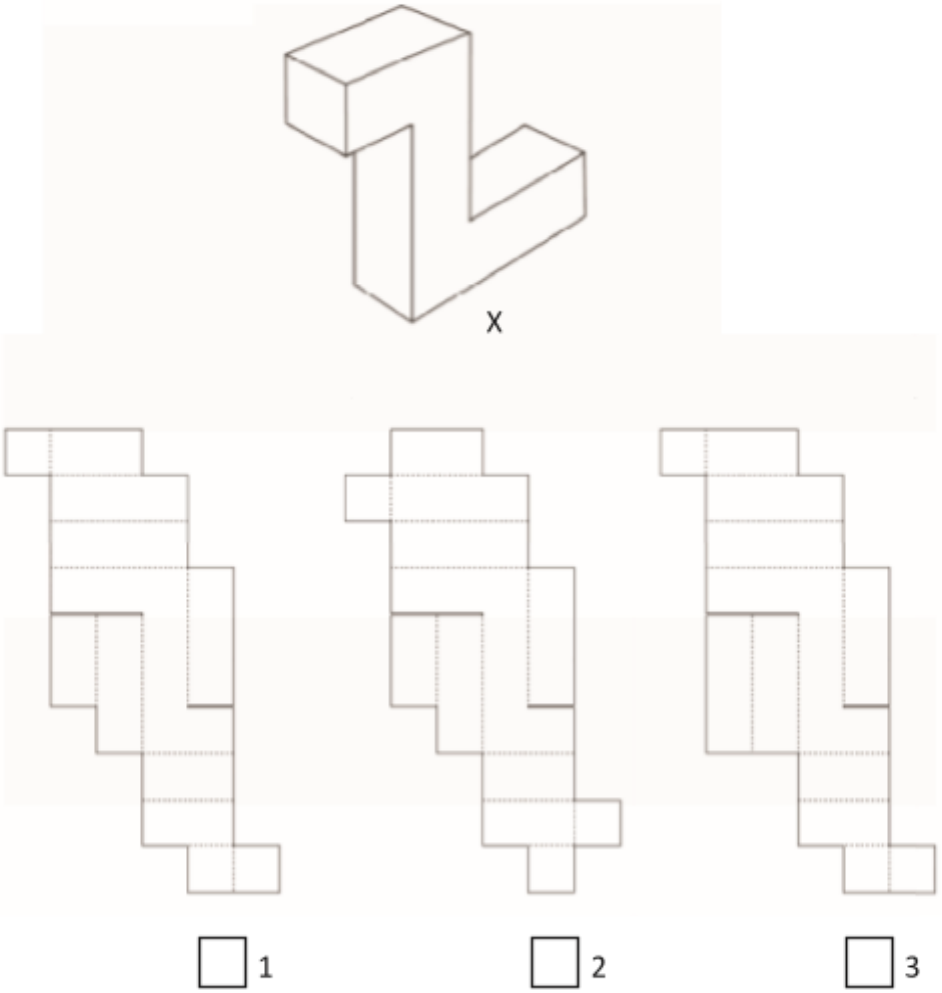

The drawing 'x' shows a closed box made out of cardboard. Below it are three unfolded (developed) views of the same cardboard box. Two of these options are correct. Select the wrong one.

6. Find out which of the figures (A), (B), (C) and (D) can be formed from the pieces given in figure (X) ?

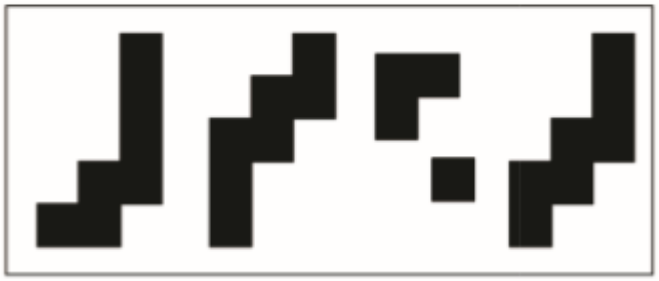

X

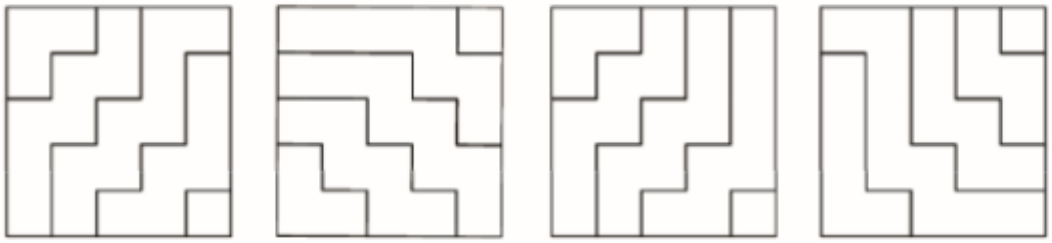

☐ A ☐ B ☐ C ☐ D

---

7. Which shape(s) fit this incomplete jigsaw?

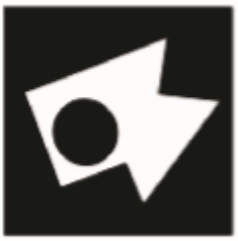

Image 1

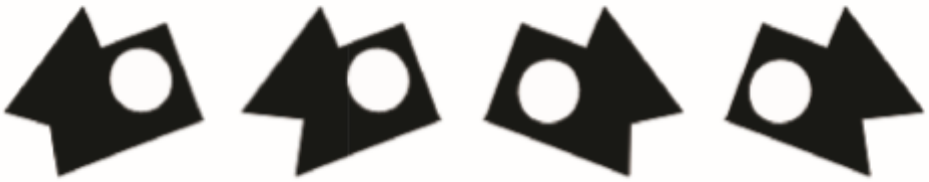

☐ A ☐ B ☐ C ☐ D

---

8. If MANGO is coded as NCQKT, how is ANANT coded?

☐ CSCPY ☐ BPDRY ☐ BSBMJ ☐ BQQMJ

9. If you rotate the word “DESIGN” 180 degrees, which letter will remain unchanged?

☐ D ☐ E ☐ S ☐ I

10.

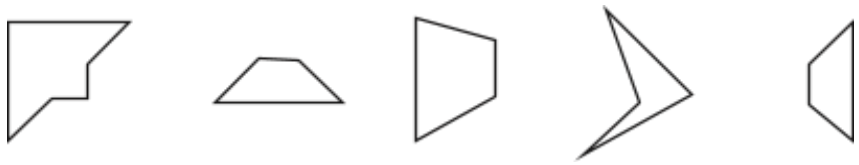

Select the alternative group, which will make a perfect square?

1 2 3 4 5

A) 1,2,3
B) 1,2,4
C) 1,2,5
D) 2,3,5

---

11. Look at this series: 7, 10, 8, 11, 9, 12, ... What number should come next?

A) 7
B) 10
C) 12
D) 13

12.

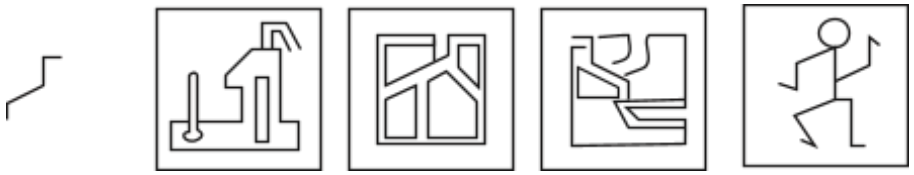

Find out the alternative figure which contains figure (X) as its part.

X 1 2 3 4

A) 1
B) 2
C) 3
D) 4

13. The term "ergonomics" is primarily concerned with

A) Aesthetics
A) Human factors and efficiency
B) Sustainability
C) Agriculture Economics

14. What does the acronym "RGB" stand for in the context of design and digital imaging?

A) Red, Green, Blue
B) Royal, Gold, Black
C) Retro, Gray, Brown
D) Redesign, Get Information, Bring Newness

15.

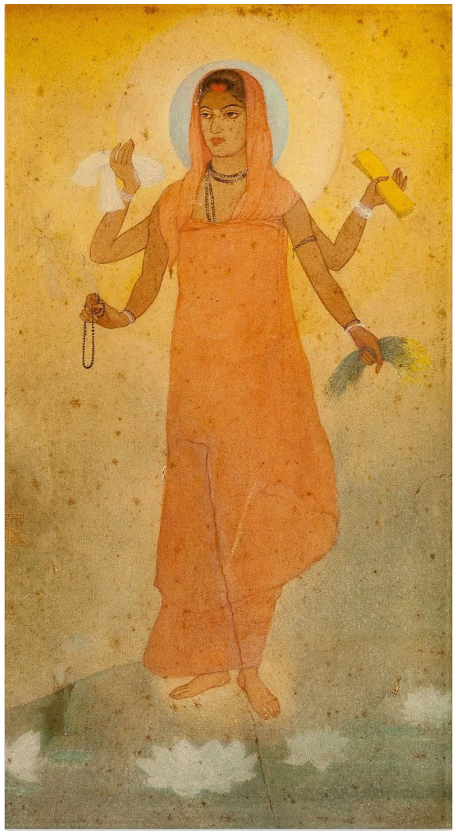

Who painted this painting titled " Bharat Mata" ?

A) Raja Ravi Varma
B) Rabindranath Tagore
C) Abanindranath Tagore
D) Nandalal Bose

16. In a three-point perspective drawing, how many vanishing points are used?

A) One
B) Two
C) Three
D) Four

17. What does UI stand for in the context of design?
A) Universal Image
B) User Interaction
C) User Interface
D) Unique Illustration

18. The traditional Japanese art of paper folding is known as:
A) Origami
B) Calligraphy
C) Ikebana
D) Haiku

19.

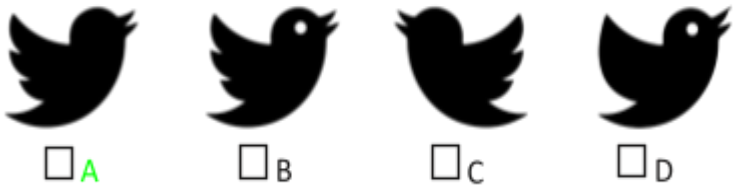

Identify the correct logo of the 'Twitter' ?

20. For a project focused on sustainability, which material would be the most environmentally friendly for creating product packaging?
A) Plastic
B) Styrofoam
C) Biodegradable cardboard
D) Aluminum

21. Which of the following is not a primary colour?
A) Red
B) Blue
C) Yellow

D) Green

22. If you mix equal parts of red and blue paint, what colour do you get?
A) Purple
B) Orange
C) Green

D) Pink

23. If you fold a piece of paper in half 3 times, how many layers will you have?

A) 6
B) 8
C) 10
D) 12

24.

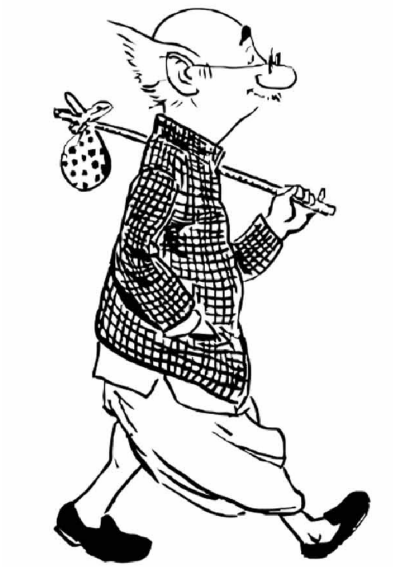

Name this character, sketched by R.K. Laxman ?

A) Babu Rao
B) The Common Man
C) Maharaja
D) Malgudi Grandpa

25.

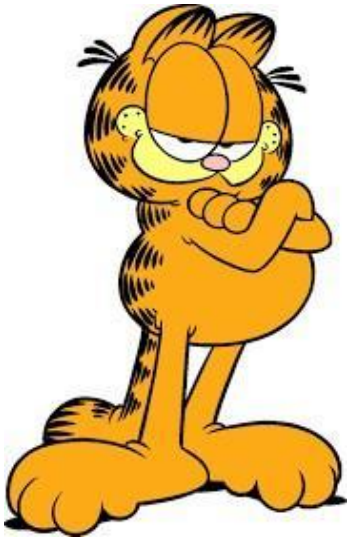

Name this character from a famous comic.

A) Popeye the Sailor
B) Sesame Street

C) Hobbes
D) Garfield

Section 3 : General Knowledge Marks : 13 x 1= 13

26. What brand is associated with the punch line "Think Different"?

A) Microsoft
B) Apple
C) Google
D) IBM

27. The Indian state known as the "Land of Five Rivers" is:

A) Punjab
B) Haryana
C) Uttar Pradesh
D) Rajasthan

28. Which of the following is a renewable source of energy?

A) Coal
B) Natural Gas
C) Solar
D) Nuclear

29. Which Indian state hosts the famous 'Horn bill' Festival?

A) Assam
B) Nagaland
C) Manipur
D) Arunachal Pradesh

30. What does the term 'OTT' stand for, in the context of media platforms?

A) Other than Terrestrial
B) On the Top
C) Over the Top
D) Over the Terrestrial

31.Which classical dance form originated in the state of Kerala?

A) Bharatanatyam
B) Kuchipudi
C) Kathakali
D) Odissi

32. Which Indian classical music instrument is a stringed instrument played with a bow?

A) Sitar
B) Sarod
C) Sarangi
D) Santoor

33. The roaring lion is an iconic logo associated with which film studio?
A) Metro-Goldwyn-Mayer (MGM)
B) Warner Brothers
C) Paramount Pictures
D) Universal Pictures

34. Who directed the critically acclaimed film "Dangal," starring Aamir Khan?
A) Karan Johar
B) Zoya Akhtar
C) Rajkumar Hirani
D) Nitesh Tiwari

35. Indian film for 93rd Oscars' Best International Feature Film ?
A) Court
B) Village Rockstars
C) Ludo
D) Jallikattu

36 . Which Indian city is famous for its blue pottery?
A) Jaipur
B) Agra
C) Varanas

D) Kolkata

37 . The traditional textile design technique of 'Ikat' is associated with which Indian states?
A) Gujarat and Rajasthan
B) Odisha and Andhra Pradesh
C) Tamil Nadu and Kerala
D) West Bengal and Assam

38 . Who directed the classic Indian film 'Pather Panchali'?
A) Satyajit Ray
B) Ritwik Ghatak
C) Mrinal Sen
D) Bimal Roy